How Many? Counting by 3, 1 to 5 groups

How many?

Count by 3: 3 6 9 12 15

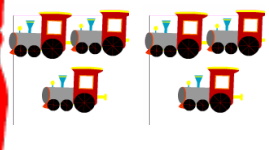

____ trains

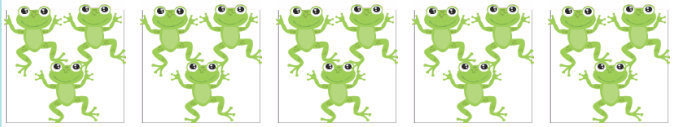

____ frogs

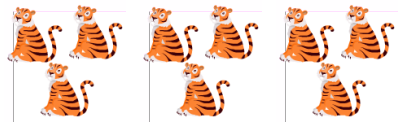

____ tigers

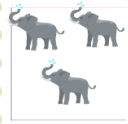

____ elephants

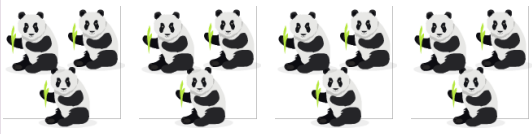

____ pandas

ReadWriteCompute.com, Creative Commons License

How Many? Counting by 3, 1 to 5 groups

Answers

[illegible]

ReadWriteCompute.com, Creative Commons License