Name_____ Date ____

Compare Number

Fewest-Most?

Write the number in each row. Write the letter for each question.

A

___pelicans

B

___crows

C

___flamingos

Which is fewest birds? A, B, or C____

Which is most birds? A, B, or C____

A

___yellow butterfly

B

___lavendar butterflies

C

___red butterflies

Which is fewest butterflies? A, B, or C____

Which is most butterflies? A, B, or C____

A

___green cars

B

___purple car

C

___yellow cars

Which is fewest cars? A, B, or C____

Which is most cars? A, B, or C____

A

___pink elephants

B

___yellow elephants

C

___purple elephants

Which is fewest elephants? A, B, or C____

Which is most elephants? A, B, or C____

A

___blue shells

B

___purple shells

C

___pink shells

Which is fewest shells? A, B, or C____

Which is most shells? A, B, or C____

A

___red bugs

B

___purple bug

C

___blue bugs

Which is fewest bugs? A, B, or C____

Which is most bugs? A, B, or C____

ReadWriteCompute.com, Creative Commons License

Answers

C: 2 flamingos is the fewest. A: 5 pelicans is the most.

A: 1 yellow butterfly is the fewest. B: 5 lavendar butterflies is the most.

B: 1 purple car is the fewest. C: 5 yellow cars is the most.

A: 2 pink elephants is the fewest. B: 5 yellow elephants is the most.

C: 2 pink shells is the fewest. B: 5 purple shells is the most.

B: 1 purple bug is the fewest. C: 5 blue bugs is the most.

ReadWriteCompute.com, Creative Commons License