ReadWriteCompute.com Name_____ Date ____

Compare Number

Fewer - More?

Write the number in each row. Write the letter for each question.

A

___red butterflies

B

___yellow butterflies

Which is fewer butterflies? A or B____

Which is more butterflies? A or B____

A

___green elephants

B

___purple elephants

Which is fewer elephants? A or B____

Which is more elephants? A or B____

A

___blue shells

B

___yellow shells

Which is fewer shells? A or B____

Which is more shells? A or B____

A

___green cars

B

___purple cars

Which is fewer cars? A or B____

Which is more cars? A or B____

A

___purple bugs

B

___blue bugs

Which is fewer bugs? A or B____

Which is more bugs? A or B____

A

___pelicans

B

___owls

Which is fewer birds? A or B____

Which is more birds? A or B____

ReadWriteCompute.com, Creative Commons License

Answers

B: 2 yellow butterflies is fewer, A: 5 red butterflies is more

A: 2 green elephants is fewer, B: 4 purple elephants is more

B: 6 yellow shells is fewer, A: 10 blue shells is more

B: 2 purple cars is fewer, A: 5 green cars is more

B: 11 blue bugs is fewer, A: 12 purple bugs is more

B: 5 owls is fewer, A: 7 pelicans is more

ReadWriteCompute.com, Creative Commons License